POWER UP!
THE SCIENCE OF ENERGY

ONTARIO
SCIENCE
CENTRE
An agency of the
Government of Ontario

HOW IT WORKS:

- There are five rounds of trivia, each with five multiple choice questions.
- You have 30 seconds to answer each question. Write down your answer (A, B, C or D) on a sheet of paper.
- Each question is worth 1 point, for a total of 25 possible points.
- What's the prize? Bragging rights and a virtual high five, of course!

ONTARIO SCIENCE CENTRE
An agency of the Government of Ontario

GROUND RULES:

- Record your answers so that you can keep score after each round.
- Be kind and respectful to your fellow players.
- Have fun!

ONTARIO SCIENCE CENTRE
An agency of the Government of Ontario

Round 1:

GENERAL ENERGY

ONTARIO SCIENCE CENTRE

An agency of the Government of Ontario

1.

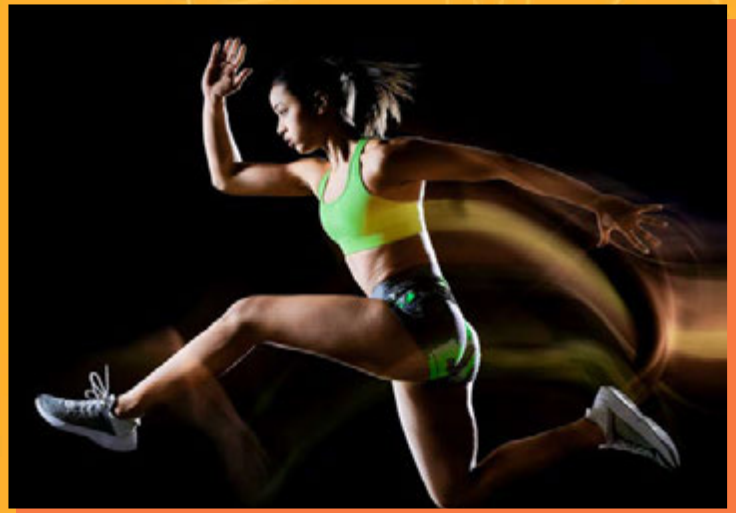

What type of energy does this image depict?

A Elastic energy

B Kinetic energy

C Potential energy

D Light energy

ONTARIO SCIENCE CENTRE
An agency of the Government of Ontario

1.

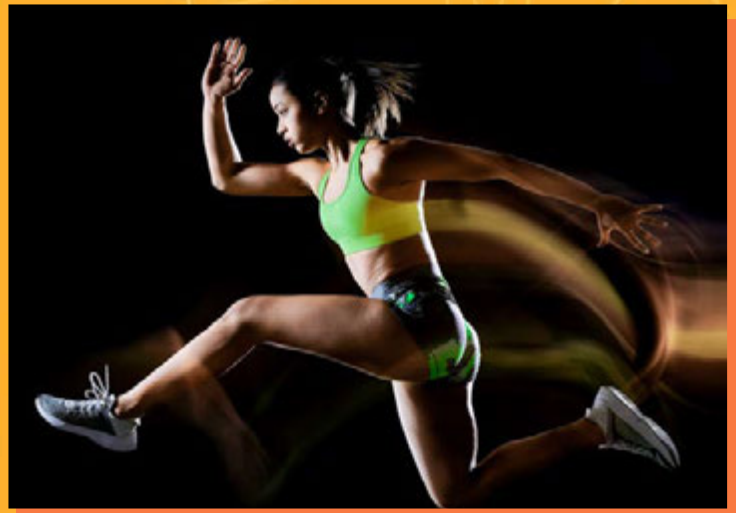

What type of energy does this image depict?

A

B Kinetic energy

C

D

ONTARIO SCIENCE CENTRE
An agency of the Government of Ontario

2.

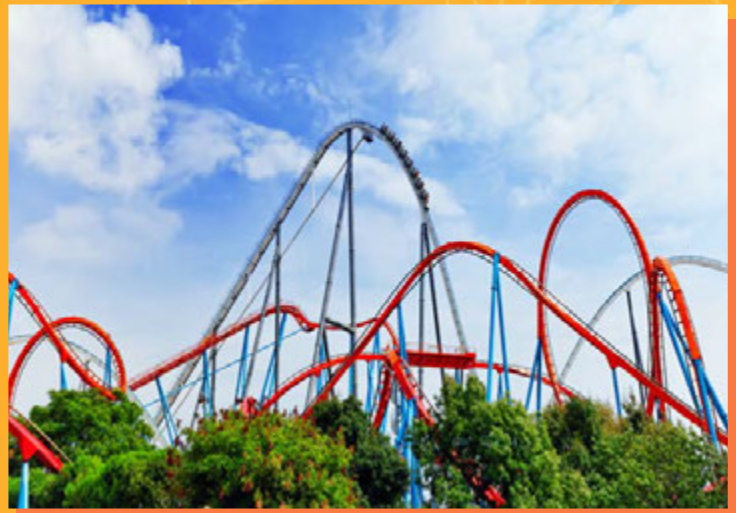

Gravitational potential energy is stored within an object due to its position relative to other objects. Where would you find the maximum potential energy on a roller coaster?

A At the top of a loop

B At the bottom of the tallest hill

C At the beginning of the ride

D At the top of the tallest hill

ONTARIO SCIENCE CENTRE
An agency of the Government of Ontario

2.

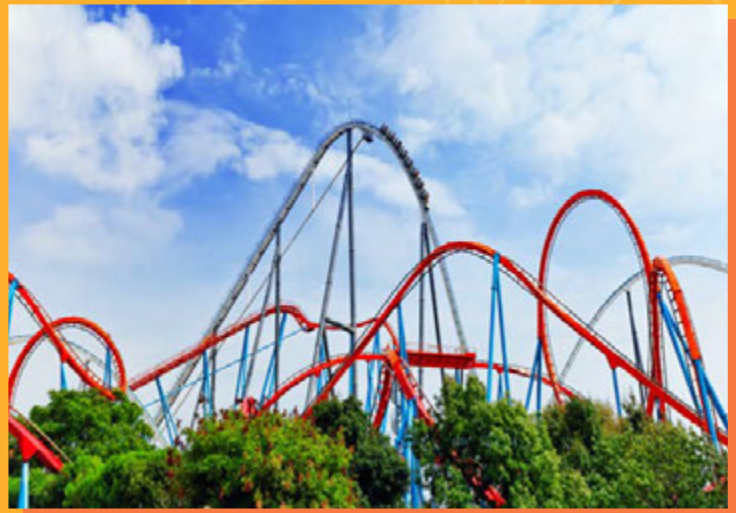

Gravitational potential energy is stored within an object due to its position relative to other objects. Where would you find the maximum potential energy on a roller coaster?

A

B

C

D At the top of the tallest hill

ONTARIO SCIENCE CENTRE
An agency of the Government of Ontario

3. Which statement about energy is true?

A Energy can be created

B Energy can be destroyed

C Energy cannot be created or destroyed

D Energy can be created and destroyed

ONTARIO SCIENCE CENTRE
An agency of the Government of Ontario

3.

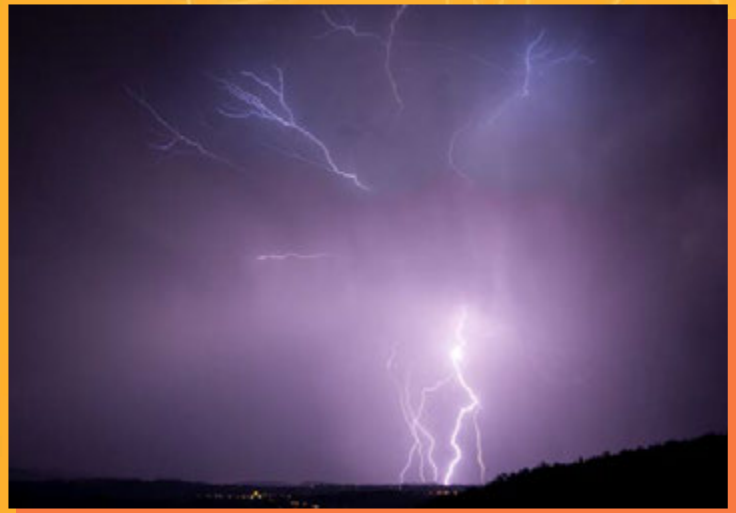

Which statement about energy is true?

A

B

C Energy cannot be created or destroyed

D

ONTARIO SCIENCE CENTRE
An agency of the Government of Ontario

4.

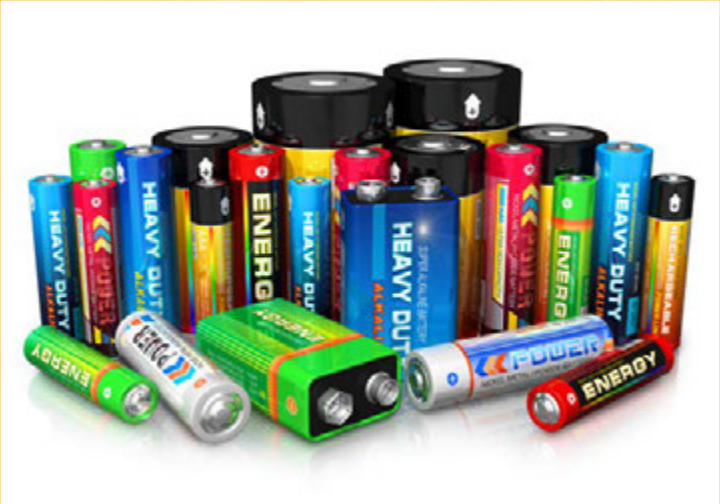

Batteries convert ____ energy into ____ energy.

A Mechanical into chemical

B Mechanical into electrical

C Chemical into electrical

D Elastic into light

ONTARIO SCIENCE CENTRE
An agency of the Government of Ontario

4.

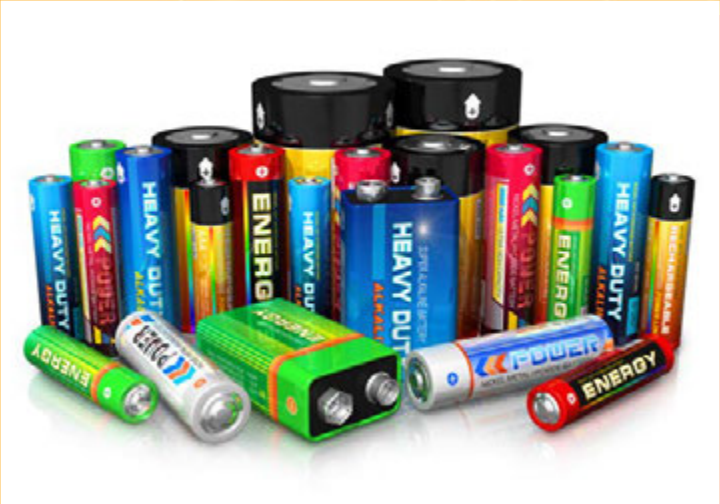

Batteries convert ——energy into—— energy.

A

B

C Chemical into electrical

D

ONTARIO SCIENCE CENTRE
An agency of the Government of Ontario

5. There is electricity in our bodies! A medical test called an electrocardiogram (EKG) is used to measure electrical activity in which organ?

A The brain

B The liver

C The lungs

D The heart

ONTARIO SCIENCE CENTRE
An agency of the Government of Ontario

5.

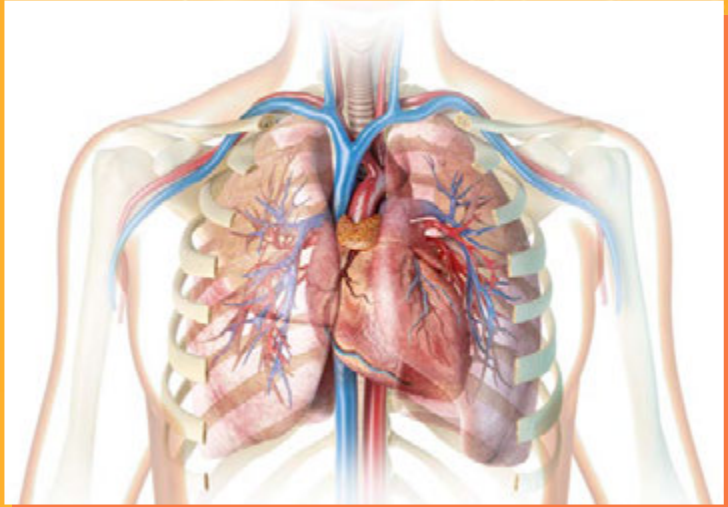

There is electricity in our bodies! A medical test called an electrocardiogram (EKG) is used to measure electrical activity in which organ?

A

B

C

D The heart

ONTARIO SCIENCE CENTRE
An agency of the Government of Ontario

Round 2:

ELECTRICITY

ONTARIO SCIENCE CENTRE

An agency of the Government of Ontario

1. Electricity is the movement of what negatively charged subatomic particles?

A Electrons

B Neutrons

C Protons

D Molecules

ONTARIO SCIENCE CENTRE
An agency of the Government of Ontario

1.

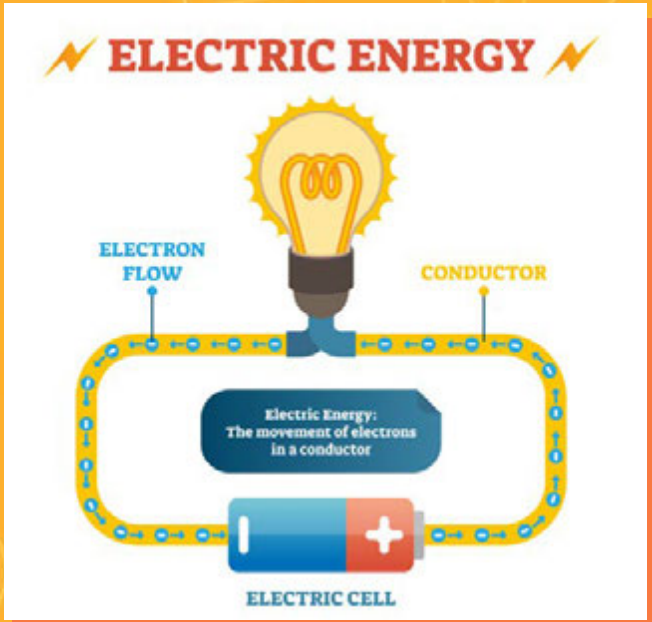

Electricity is the movement of what negatively charged subatomic particles?

A Electrons

B

C

D

ONTARIO SCIENCE CENTRE
An agency of the Government of Ontario

2.

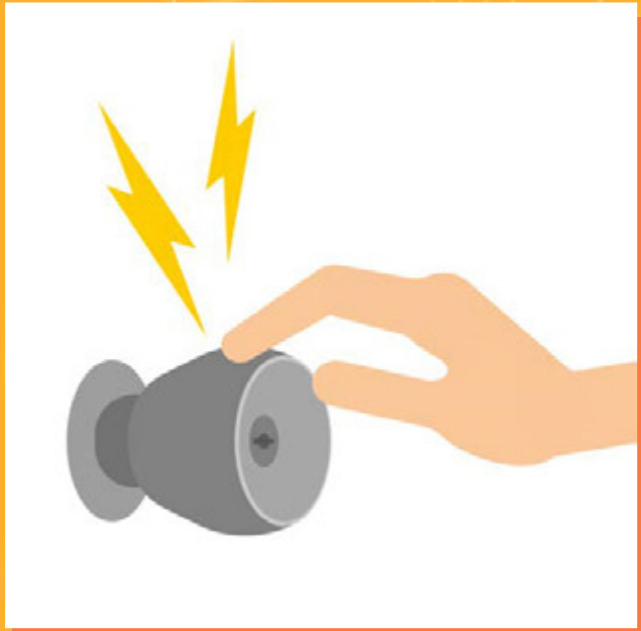

Static electricity occurs when negative charges from two separate objects interact. What happens when these charges meet?

A They are attracted to each other

B They repel each other

C They jump over each other

D They bounce off each other

ONTARIO SCIENCE CENTRE
An agency of the Government of Ontario

2.

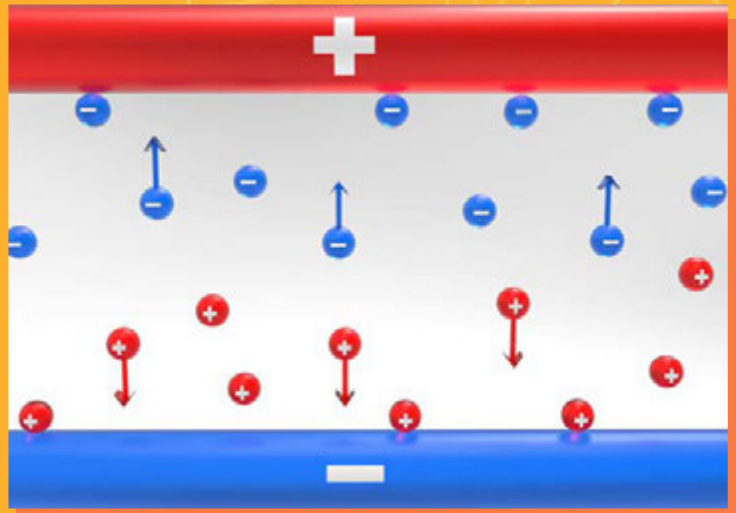

Static electricity occurs when negative charges from two separate objects interact. What happens when these charges meet?

A

B They repel each other

C

D

ONTARIO SCIENCE CENTRE
An agency of the Government of Ontario

3. Electric current cannot flow easily through rubber, plastic, wood or glass. What are these types of materials called?

A Conductors

B Insulators

C Polymers

D Wires

ONTARIO SCIENCE CENTRE
An agency of the Government of Ontario

3.

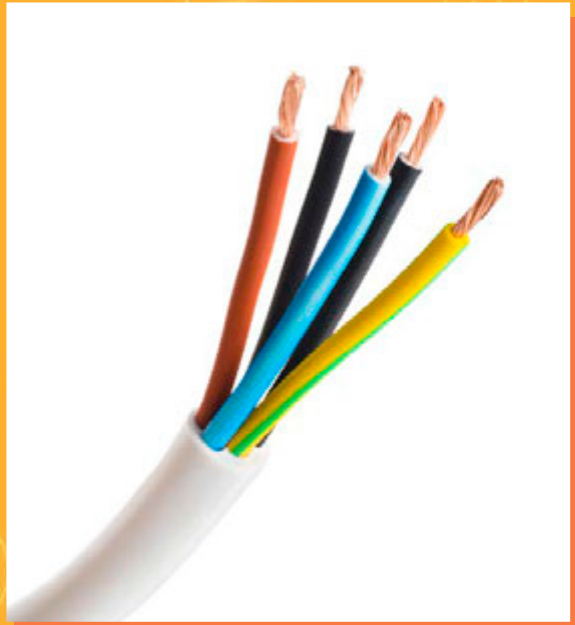

Electric current cannot flow easily through rubber, plastic, wood or glass. What are these types of materials called?

A

B **Insulators**

C

D

ONTARIO SCIENCE CENTRE
An agency of the Government of Ontario

4.

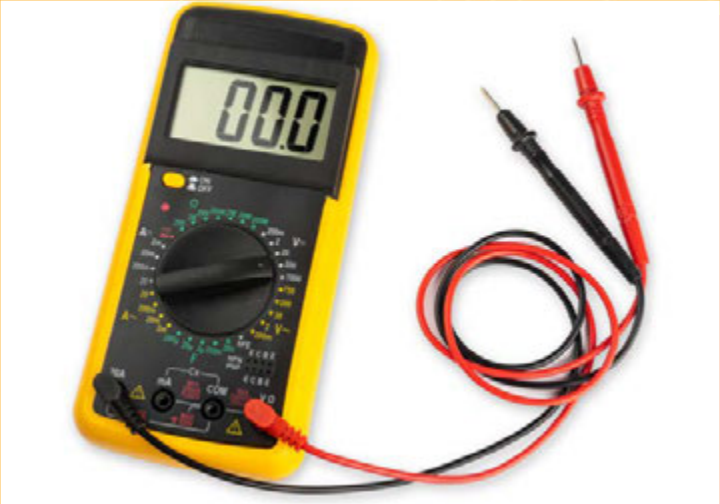

What unit is used to measure electric current?

A Volts

B Ohms

C Amperes

D Watts

ONTARIO SCIENCE CENTRE
An agency of the Government of Ontario

4.

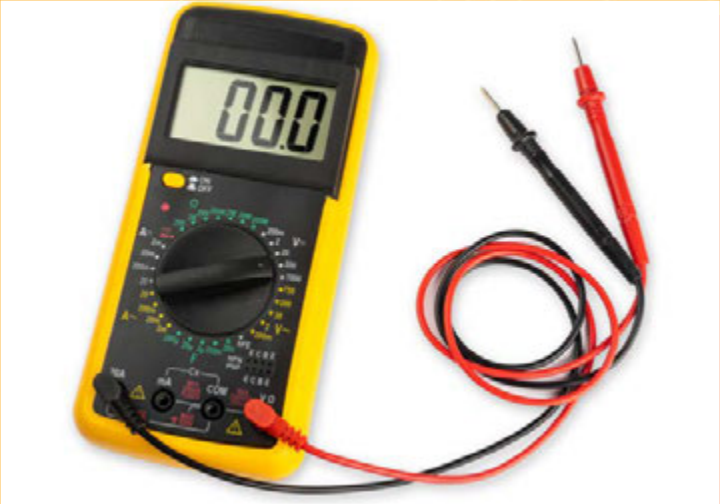

What unit is used to measure electric current?

A

B

C Amperes

D

ONTARIO SCIENCE CENTRE
An agency of the Government of Ontario

5.

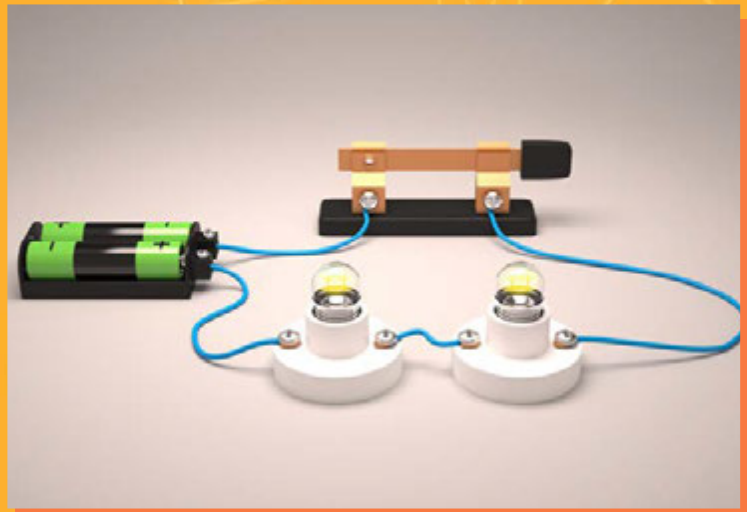

There are two types of current electricity: alternating current (AC) and direct current (DC). This simple circuit is using DC. How are the electrons behaving?

A They are flowing back and forth in the circuit

B They are flowing in one direction

C They are not moving

D They are disappearing

ONTARIO SCIENCE CENTRE
An agency of the Government of Ontario

5.

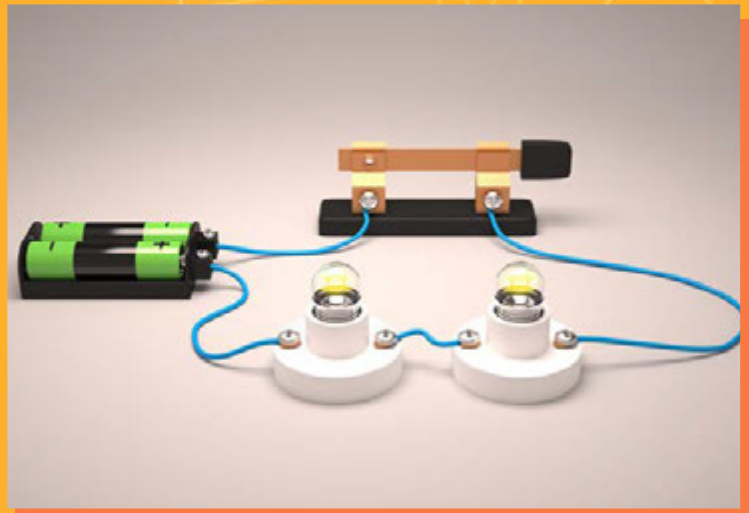

There are two types of current electricity: alternating current (AC) and direct current (DC). This simple circuit is using DC. How are the electrons behaving?

A

B They are flowing in one direction

C

D

ONTARIO SCIENCE CENTRE
An agency of the Government of Ontario

Round 3:

NON-RENEWABLE ENERGY

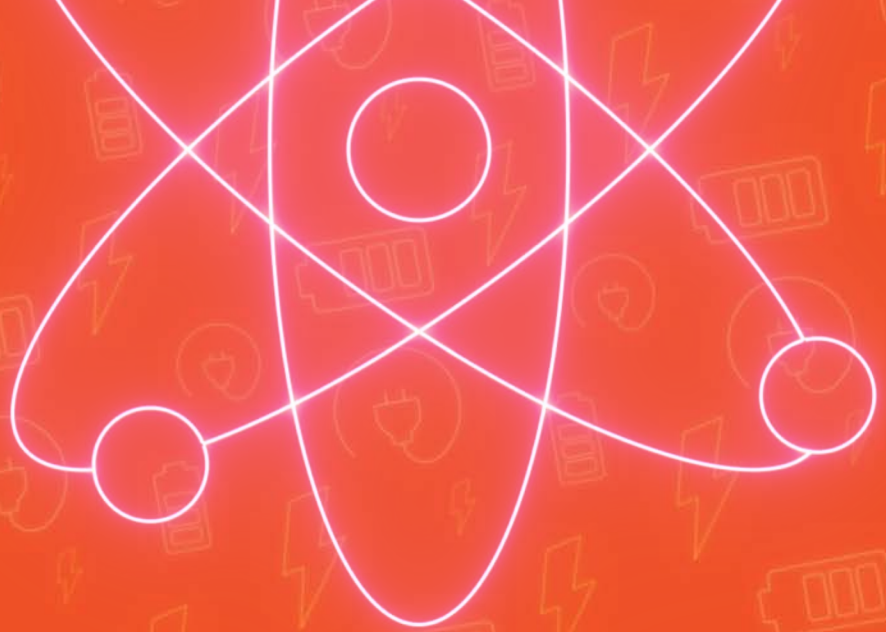

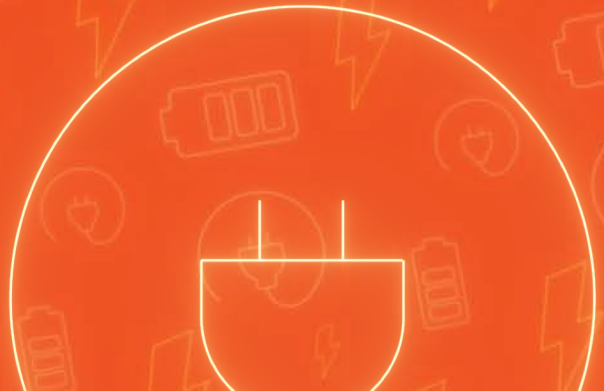

ONTARIO SCIENCE CENTRE
An agency of the Government of Ontario

1. Non-renewable energy resources are natural resources that will deplete over the next thousands or millions of years. What are examples of non-renewable energy?

A Nuclear, oil and natural gas

B Wind and solar

C Geothermal and biofuel

D Nuclear and tidal

ONTARIO SCIENCE CENTRE
An agency of the Government of Ontario

1.

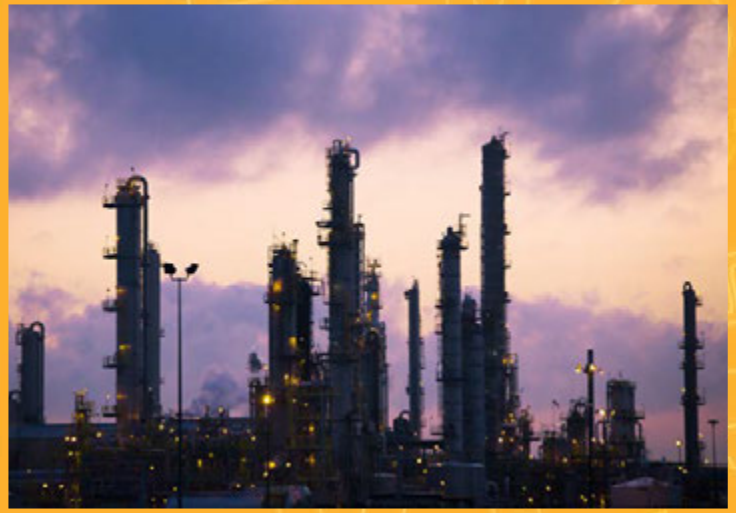

Non-renewable energy resources are natural resources that will deplete over the next thousands or millions of years. What are examples of non-renewable energy?

A Nuclear, oil and natural gas

B

C

D

ONTARIO SCIENCE CENTRE
An agency of the Government of Ontario

2.

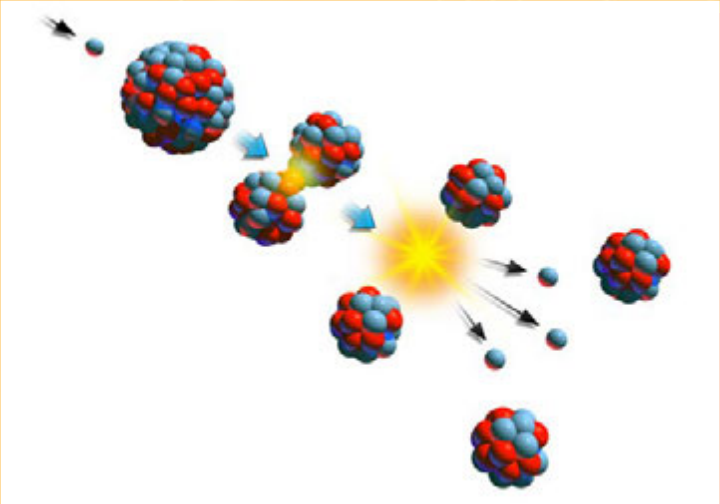

In Canada, nuclear power plants use CANDU reactors to split uranium atoms in order to give off heat energy. What is this splitting process called?

A Fusion

B Plowing

C Ripping

D Fission

ONTARIO SCIENCE CENTRE
An agency of the Government of Ontario

2.

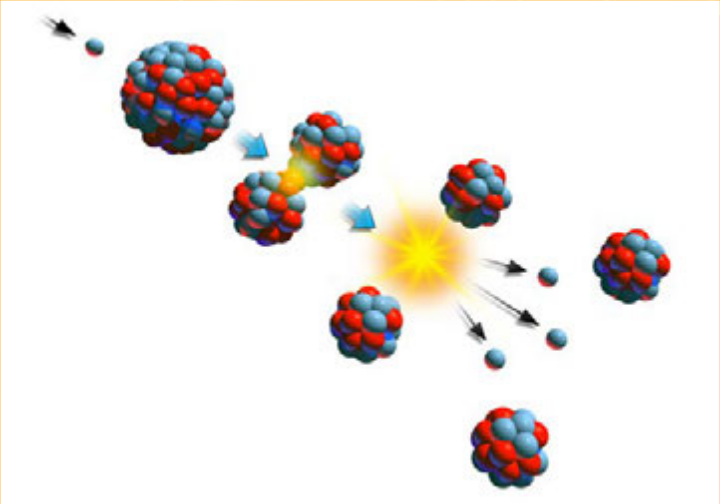

In Canada, nuclear power plants use CANDU reactors to split uranium atoms in order to give off heat energy. What is this splitting process called?

A

B

C

D Fission

ONTARIO SCIENCE CENTRE
An agency of the Government of Ontario

3.

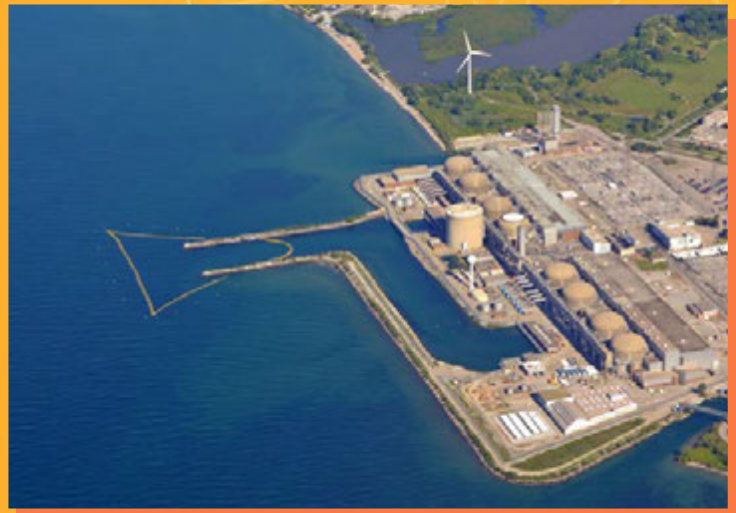

What percentage of Ontario’s electricity is produced by the province's three nuclear facilities?

A About 60%

B About 40%

C About 30%

D About 10%

ONTARIO SCIENCE CENTRE
An agency of the Government of Ontario

3.

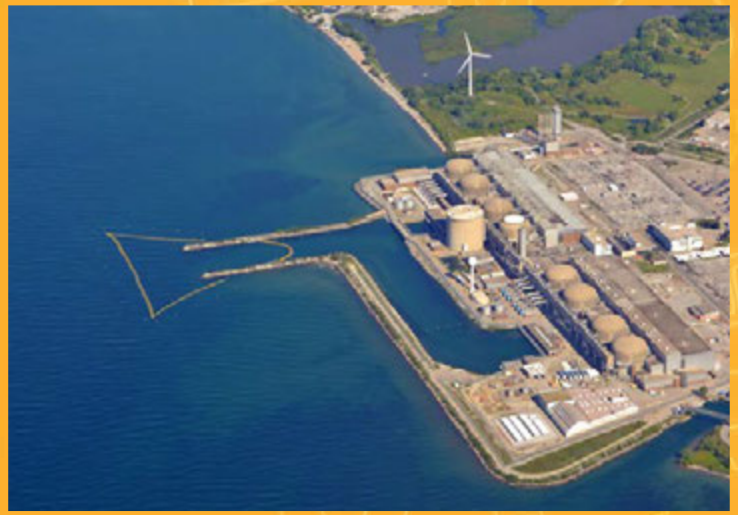

What percentage of Ontario’s electricity is produced by the province's three nuclear facilities?

A **About 60%**

B

C

D

ONTARIO SCIENCE CENTRE
An agency of the Government of Ontario

4. Fossil fuels are formed from the ancient remains of plants and animals. Which of the following are different types of fossil fuels?

A Glass, diamonds and copper

B Oil, tar and wind

C Oil, natural gas and petroleum

D Natural gas, aluminum and gold

ONTARIO SCIENCE CENTRE
An agency of the Government of Ontario

4.

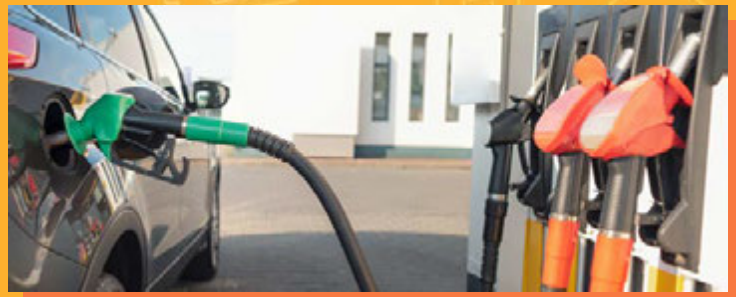

Fossil fuels are formed from the ancient remains of plants and animals. Which of the following are different types of fossil fuels?

A

B

C Oil, natural gas and petroleum

D

ONTARIO SCIENCE CENTRE
An agency of the Government of Ontario

5. What colourless, odourless and flammable chemical compound is the main component of natural gas?

A Butane

B Carbon dioxide

C Ethanol

D Methane

ONTARIO SCIENCE CENTRE
An agency of the Government of Ontario

5.

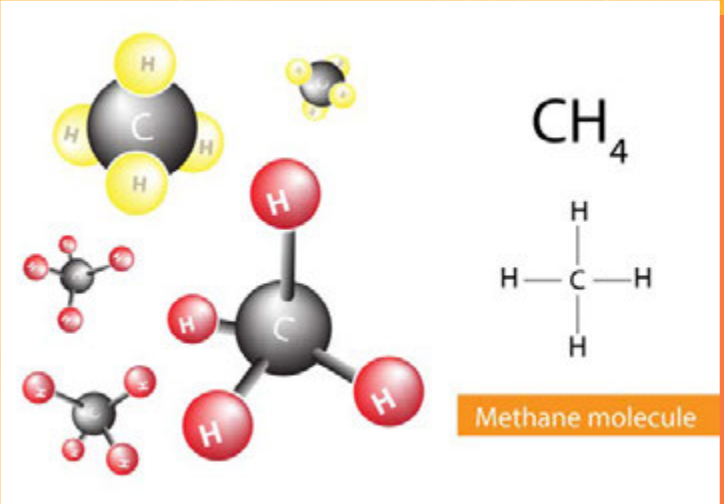

What colourless, odourless and flammable chemical compound is the main component of natural gas?

A

B

C

D **Methane**

ONTARIO SCIENCE CENTRE
An agency of the Government of Ontario

Round 4:

RENEWABLE ENERGY

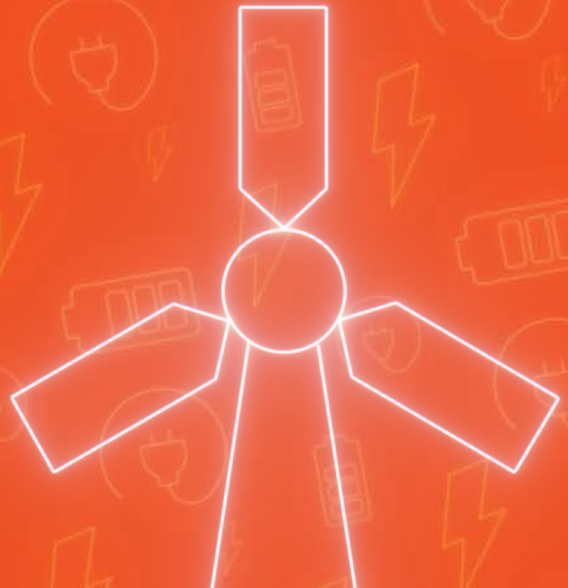

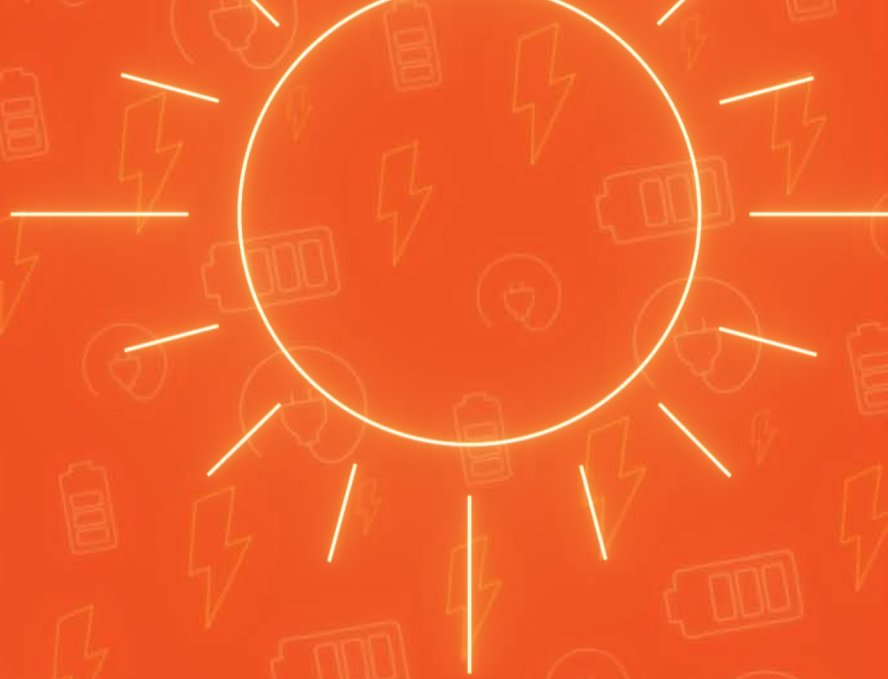

ONTARIO SCIENCE CENTRE
An agency of the Government of Ontario

1. Which of these energy sources are renewable?

A Hydro

B Wind

C Solar

D All of the above

ONTARIO SCIENCE CENTRE
An agency of the Government of Ontario

1. Which of these energy sources are renewable?

A

B

C

D All of the above

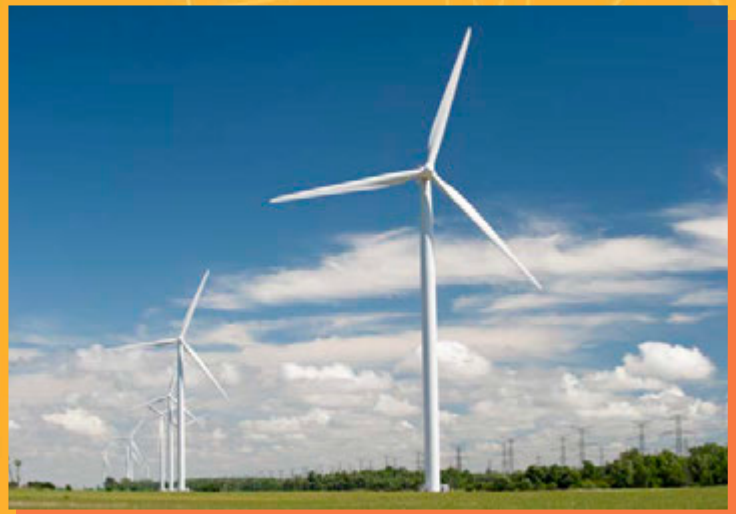

ONTARIO SCIENCE CENTRE
An agency of the Government of Ontario

2. What is the main source of energy in Canada?

A Hydro

B Nuclear

C Natural gas

D Wind

ONTARIO SCIENCE CENTRE
An agency of the Government of Ontario

2. What is the main source of energy in Canada?

A Hydro

B

C

D

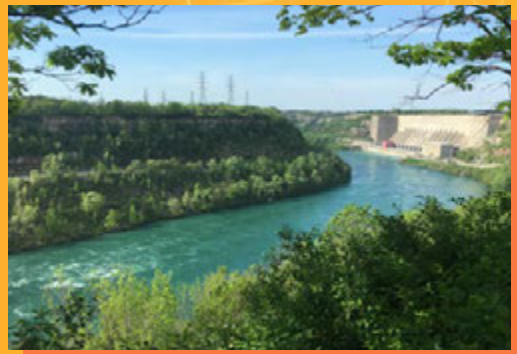

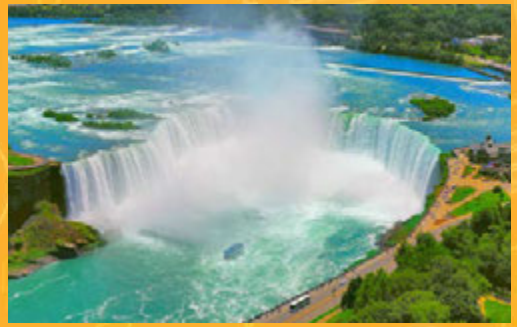

ONTARIO SCIENCE CENTRE
An agency of the Government of Ontario

3.

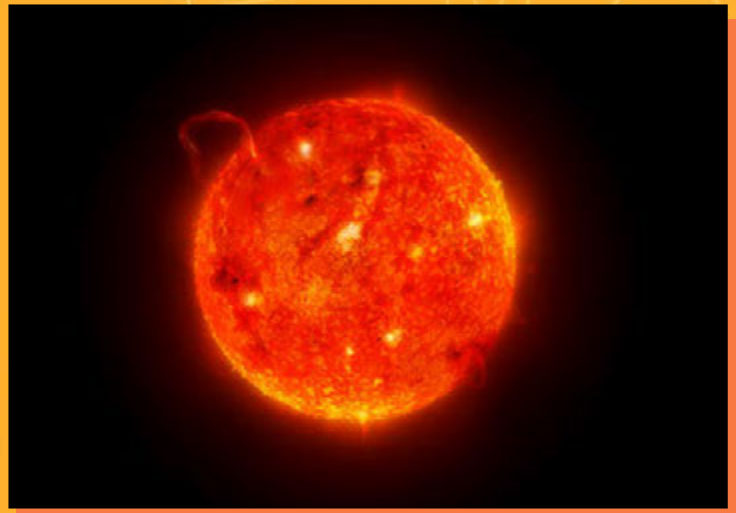

Through what process does the Sun get its energy?

A Nuclear fission

B Nuclear fusion

C Gravity

D Star power

ONTARIO SCIENCE CENTRE
An agency of the Government of Ontario

3. Through what process does the Sun get its energy?

A

B **Nuclear fusion**

C

D

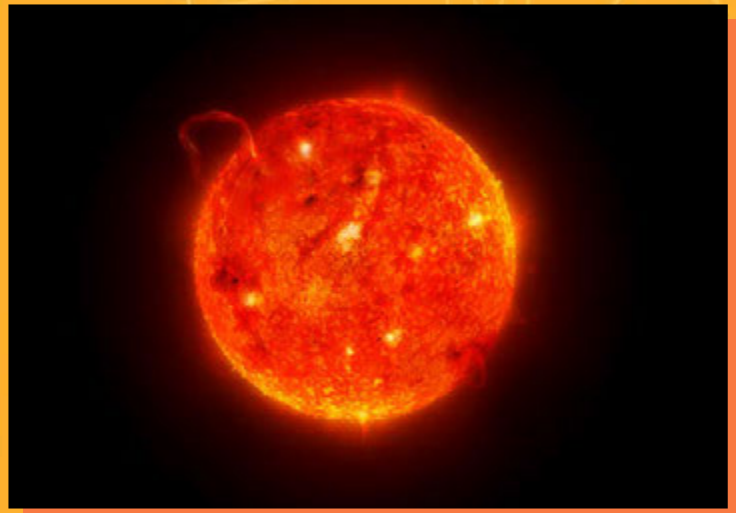

ONTARIO SCIENCE CENTRE
An agency of the Government of Ontario

4.

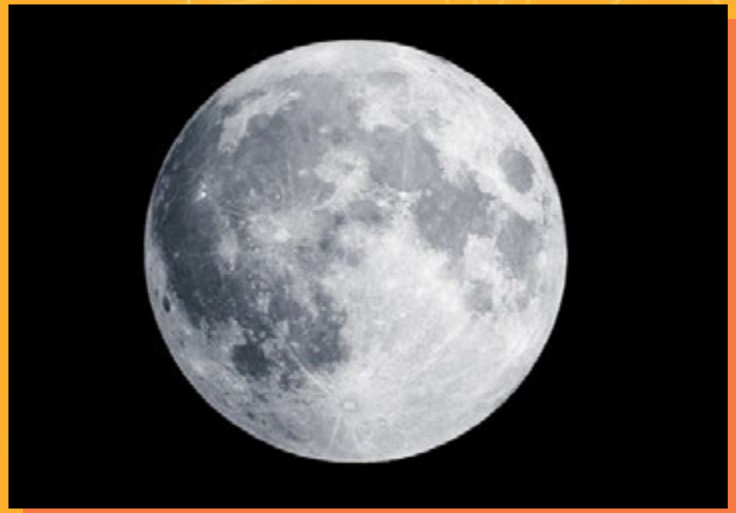

What type of renewable energy uses the Moon's gravitational pull on Earth?

A Geothermal

B Tidal

C Solar

D Lunar

ONTARIO SCIENCE CENTRE
An agency of the Government of Ontario

4. What type of renewable energy uses the Moon's gravitational pull on Earth?

A

B Tidal

C

D

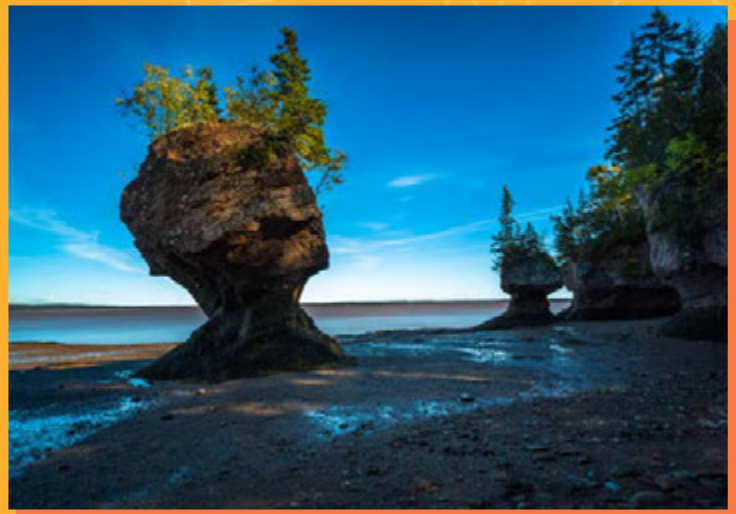

ONTARIO SCIENCE CENTRE
An agency of the Government of Ontario

5. Which of these are sources of biofuel?

A Landfills

B Food waste compost

C Cow farts

D All of the above

ONTARIO SCIENCE CENTRE
An agency of the Government of Ontario

5. Which of these are sources of biofuel?

A

B

C

D All of the above

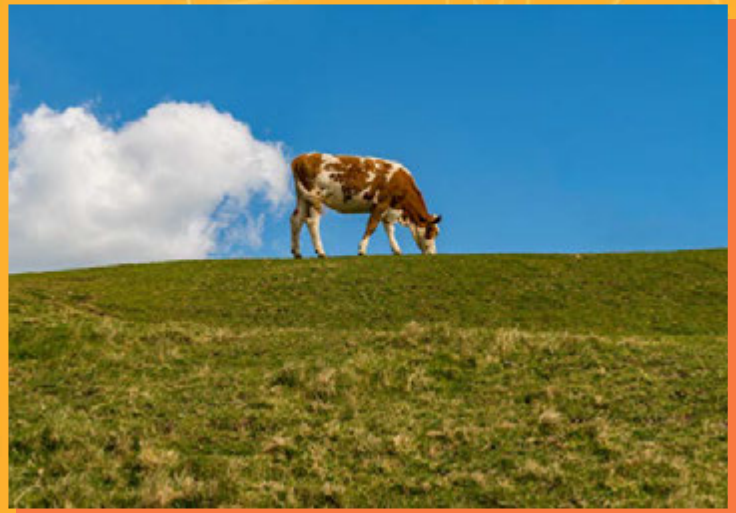

ONTARIO SCIENCE CENTRE
An agency of the Government of Ontario

Round 5:

GENERAL ENERGY KNOWLEDGE

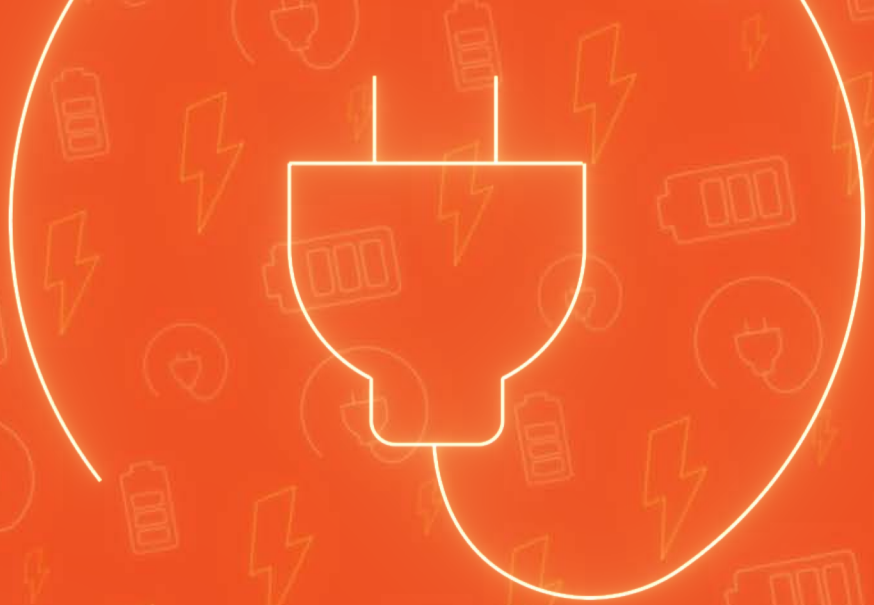

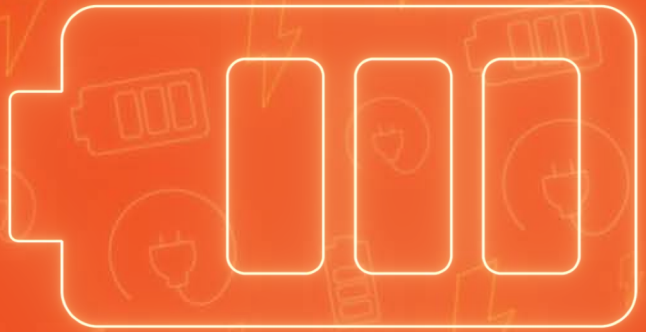

ONTARIO SCIENCE CENTRE
An agency of the Government of Ontario

1.

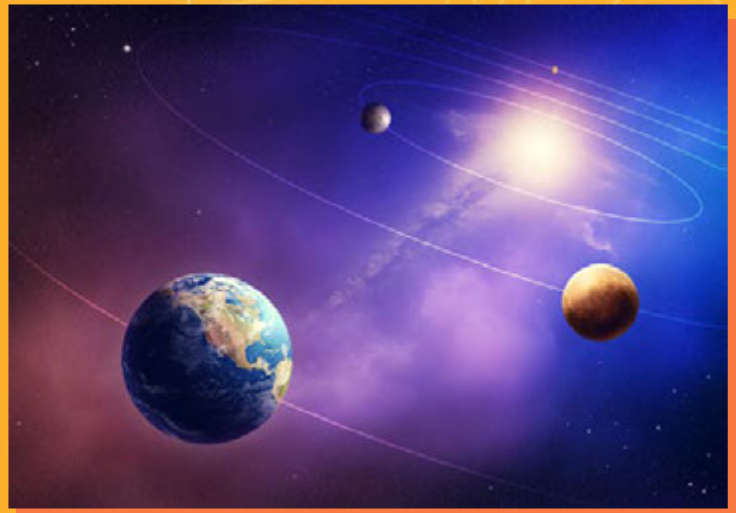

What form of energy keeps the planets in orbit around the Sun?

A Kinetic energy

B Nuclear energy

C Elastic energy

D Gravitational energy

ONTARIO SCIENCE CENTRE
An agency of the Government of Ontario

1.

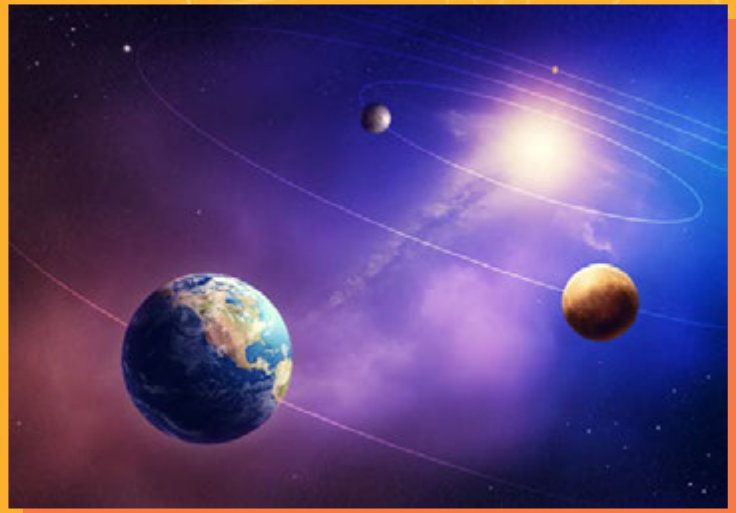

What form of energy keeps the planets in orbit around the Sun?

A

B

C

D **Gravitational energy**

ONTARIO SCIENCE CENTRE
An agency of the Government of Ontario

2.

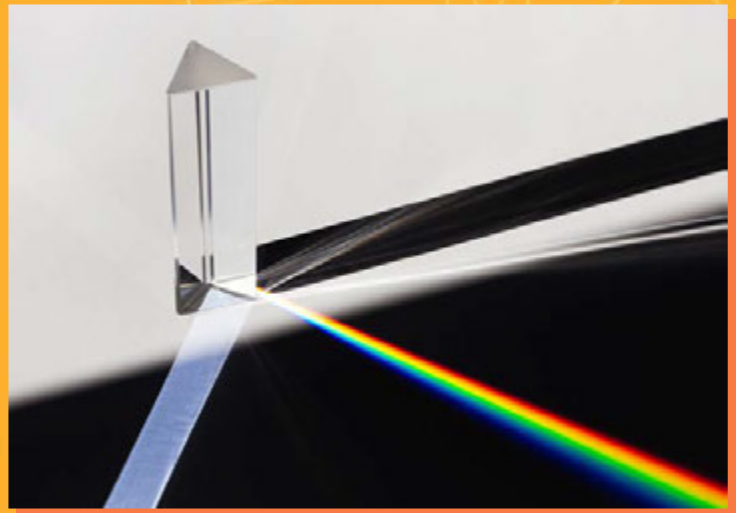

What type of light does sunscreen help protect us from?

A X-ray

B Ultraviolet

C Infrared

D Microwave

ONTARIO SCIENCE CENTRE
An agency of the Government of Ontario

2.

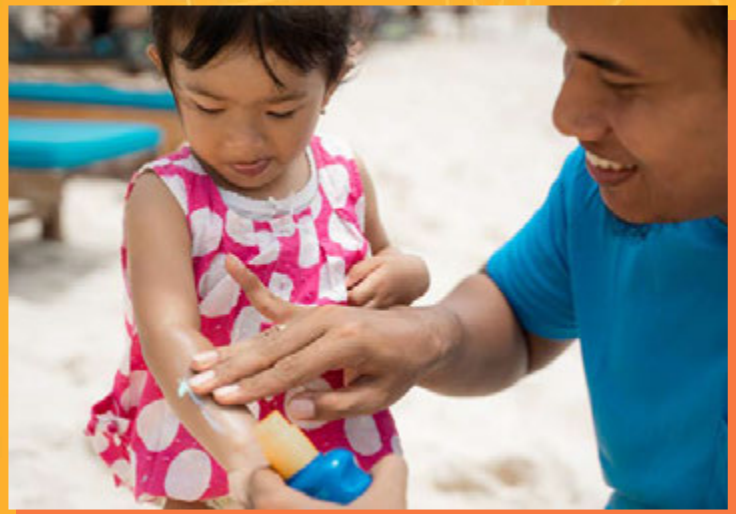

What type of light does sunscreen help protect us from?

A

B **Ultraviolet**

C

D

ONTARIO SCIENCE CENTRE
An agency of the Government of Ontario

3.

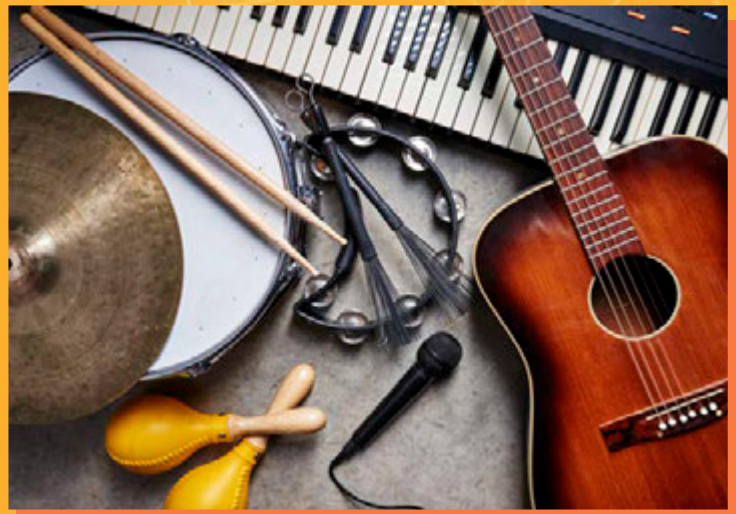

How do musical instruments produce sound energy?

A Through rhythm

B Through vibrations

C Through harmony

D Through sonic boom

ONTARIO SCIENCE CENTRE
An agency of the Government of Ontario

3.

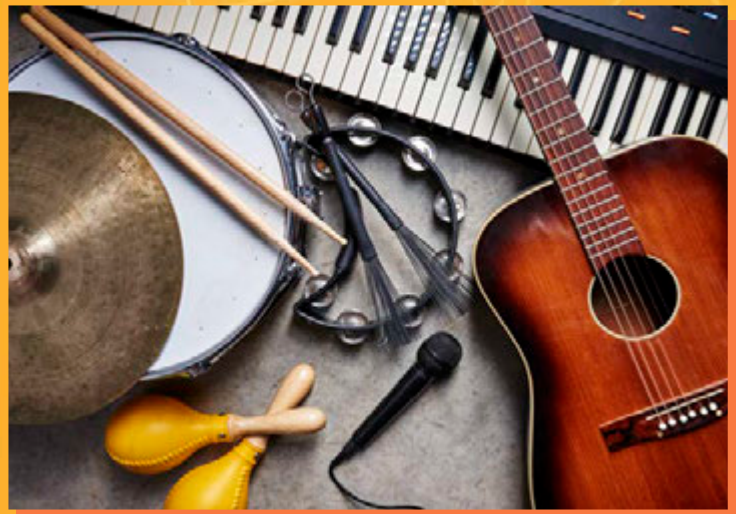

How do musical instruments produce sound energy?

A

B Through vibrations

C

D

ONTARIO SCIENCE CENTRE
An agency of the Government of Ontario

4.

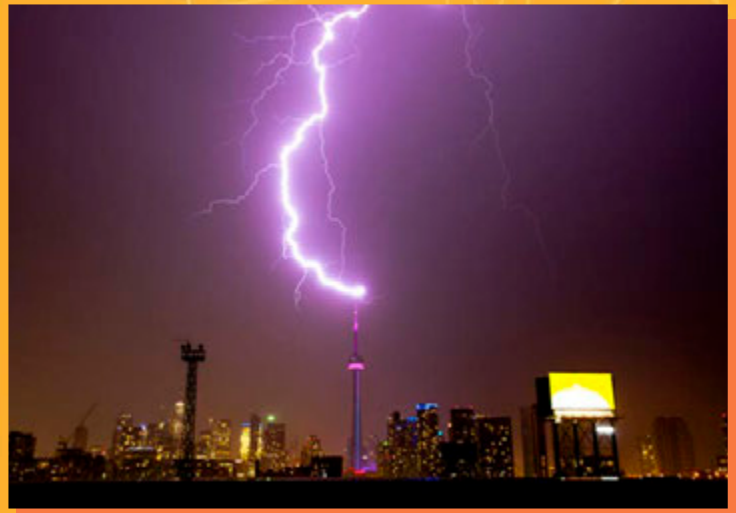

What type of energy transformation occurs when a bolt of lightning strikes the CN Tower?

A Electrical to thermal

B Gravitational to light

C Electrical to chemical

D All of the above

ONTARIO SCIENCE CENTRE
An agency of the Government of Ontario

4.

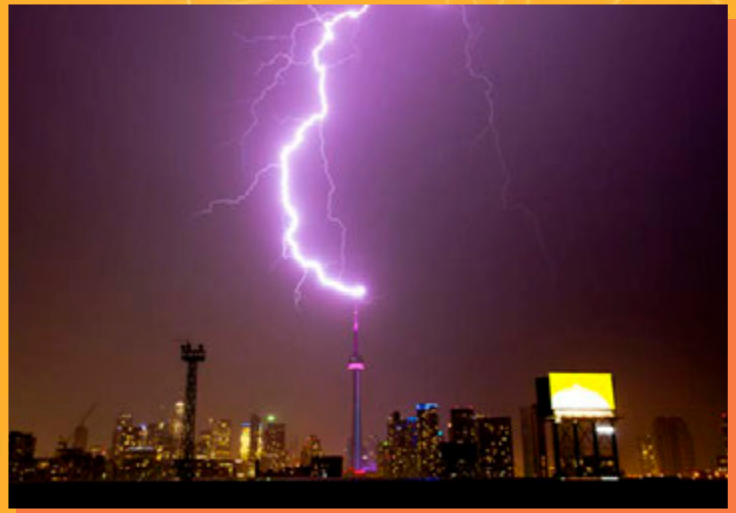

What type of energy transformation occurs when a bolt of lightning strikes the CN Tower?

A Electrical to thermal

B

C

D

ONTARIO SCIENCE CENTRE
An agency of the Government of Ontario

5. Which phenomena releases the most energy?

A Lightning strikes

B Volcano eruptions

C Solar wind

D Gamma-ray bursts

ONTARIO SCIENCE CENTRE
An agency of the Government of Ontario

5.

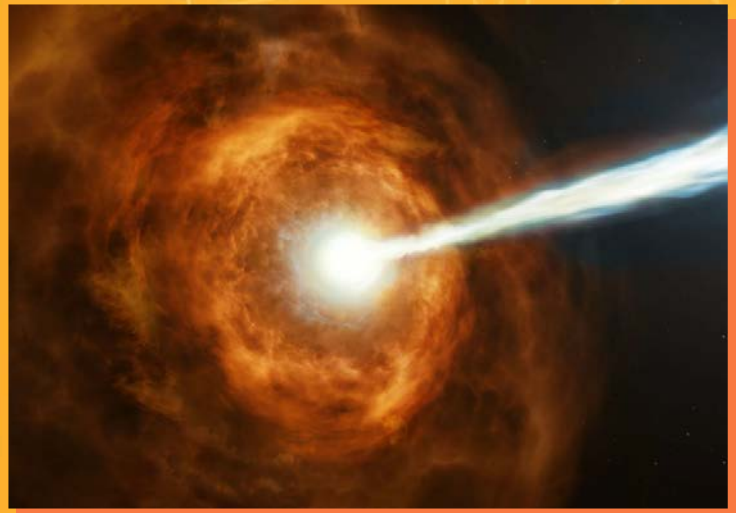

Which phenomena releases the most energy?

A

B

C

D Gamma-ray bursts

Image source: NASA

ONTARIO SCIENCE CENTRE
An agency of the Government of Ontario

TALLY YOUR SCORE:

Time to tally up your score! Give yourself one point for each correct answer up to a total possible score of 25 points.

ONTARIO SCIENCE CENTRE
An agency of the Government of Ontario

ANSWER KEY

ROUND 1: General Energy	ROUND 2: Electricity	ROUND 3: Non-renewable Energy	ROUND 4: Renewable Energy	ROUND 5: General Energy
1. B	1. A	1. A	1. D	1. D
2. D	2. B	2. D	2. A	2. B
3. C	3. B	3. A	3. B	3. B
4. C	4. C	4. C	4. B	4. A
5. D	5. B	5. D	5. D	5. D

ONTARIO SCIENCE CENTRE
An agency of the Government of Ontario

THANK YOU FOR PLAYING!

Lead Partner

ieso

Connecting Today. Powering Tomorrow.

Supporting Partner

ENBRIDGE

Life Takes Energy